Cosmo School

Final Term , "Practice work " 2020

Class: One Subject: Math Topic:Shapes Revision Worksheet Date-20/10/2020

1. Identify and colour the correct shapes;

Cube	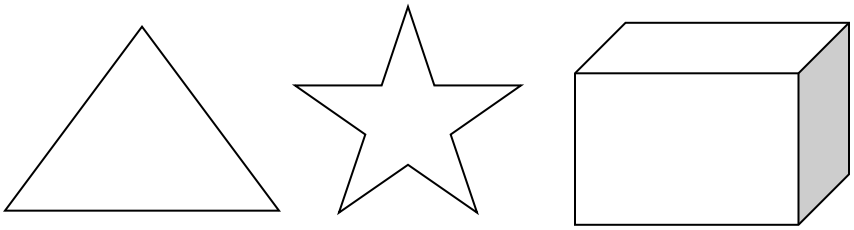
Cone	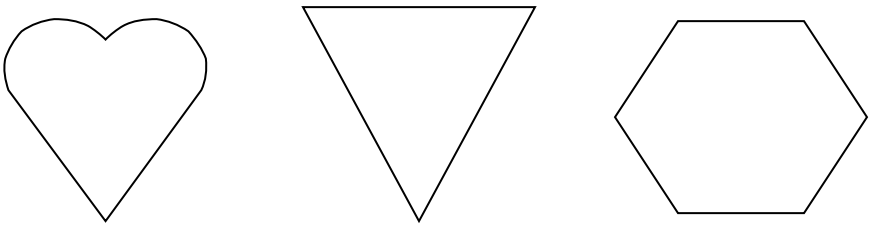
Cylinder	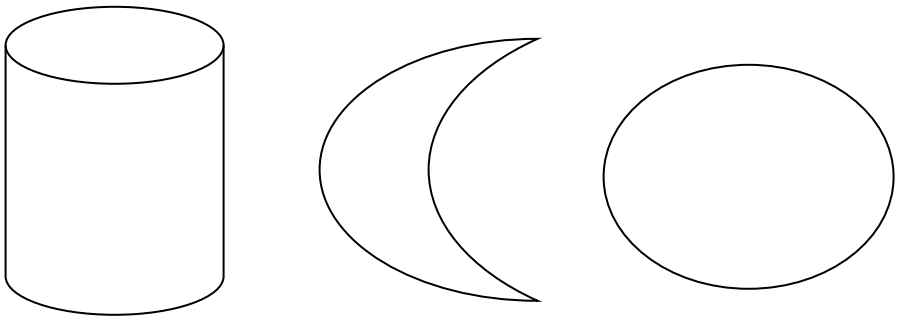

2.

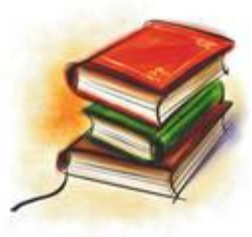

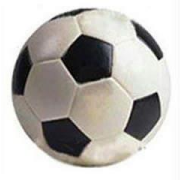

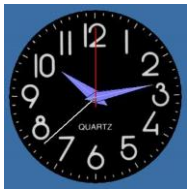

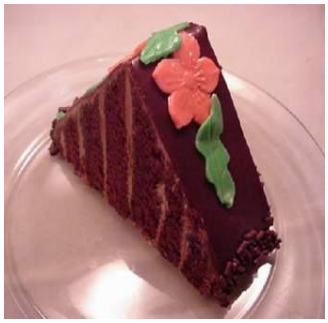

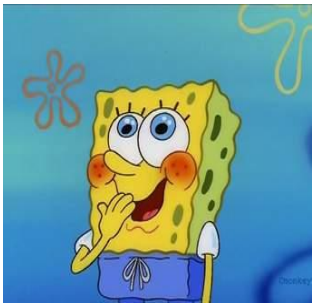

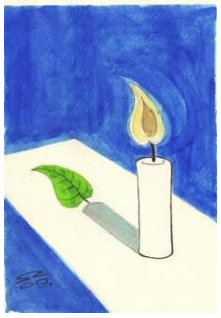

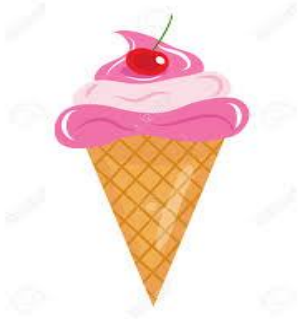

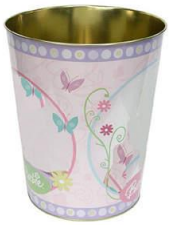

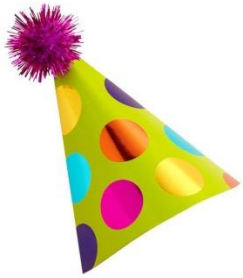

Write the name of each shape with these following words in the blank boxes:

cube cylinder cuboid cone sphere

Tahsina Akter

Class-One, Math